123 **1 2 3 4** ≈

Om tiotalssiffran är 1, 2, 3, 4: avrunda nedåt.

≈ 200

Avrunda nedåt till närmaste hundratal. Ringa in.

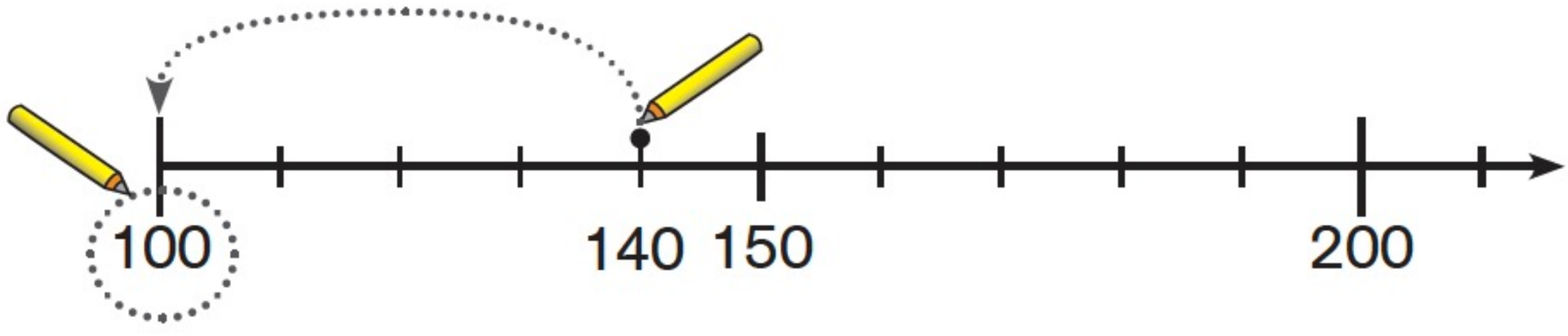

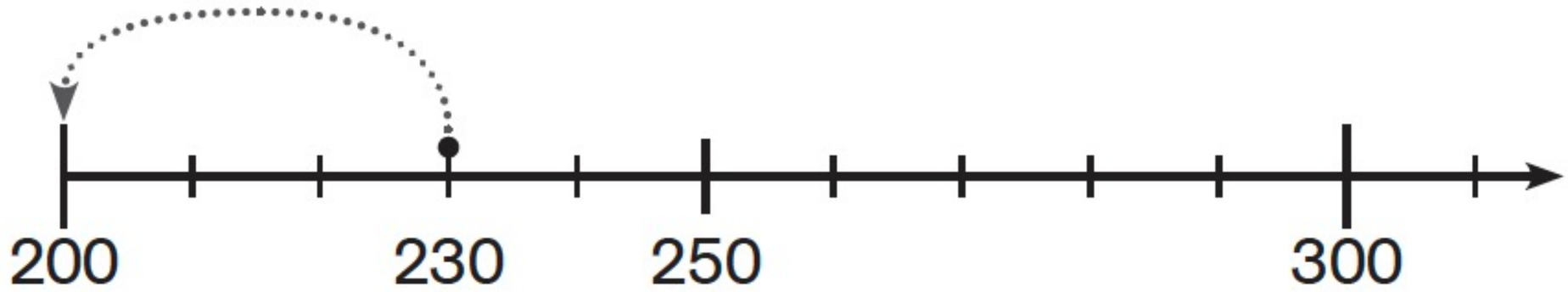

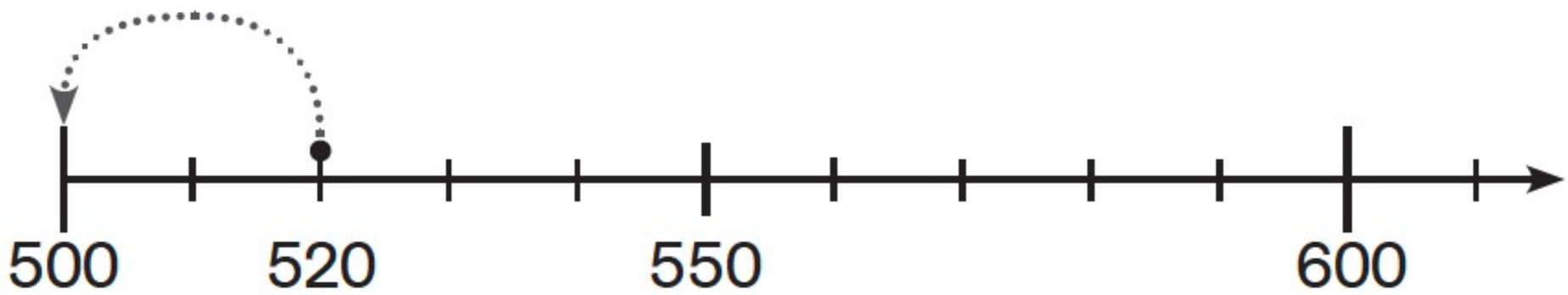

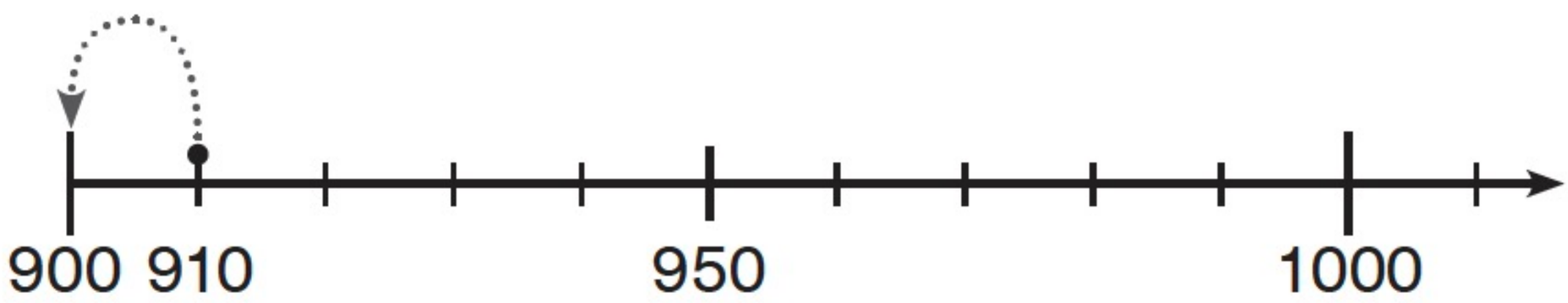

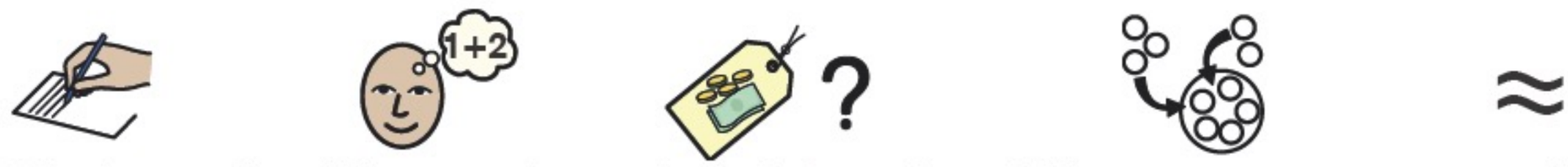

Skriv och räkna ut vad det kostar tillsammans ungefär.

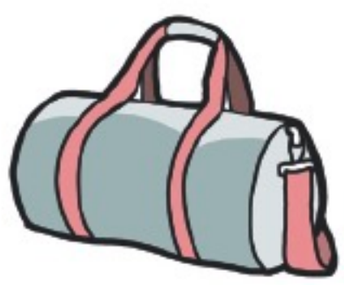

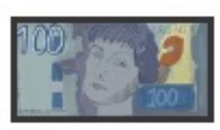

130 kr ≈ _____kr

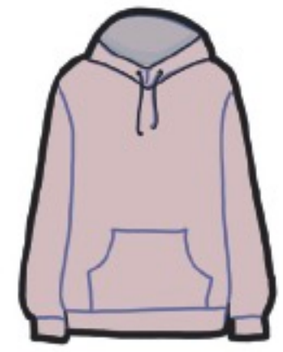

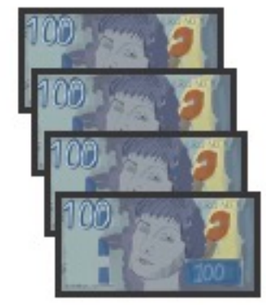

410 kr ≈ _____kr

130 kr + 410 kr ≈ _____kr + _____kr = _____kr

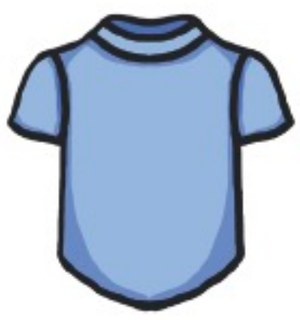

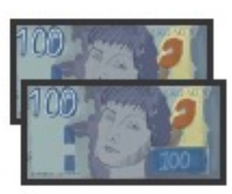

220 kr ≈ _____kr

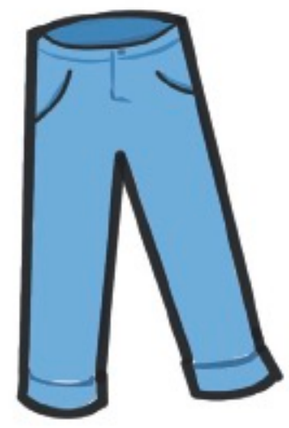

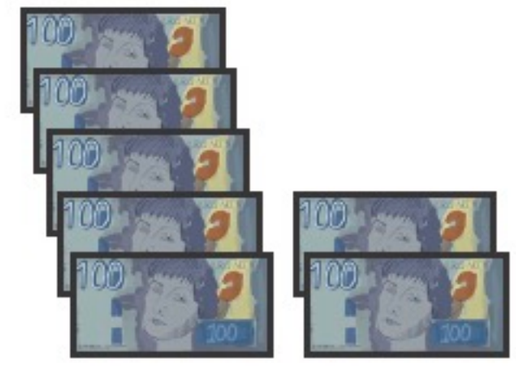

650 kr ≈ _____kr

220 kr + 650 kr ≈ _____kr + _____kr = _____kr

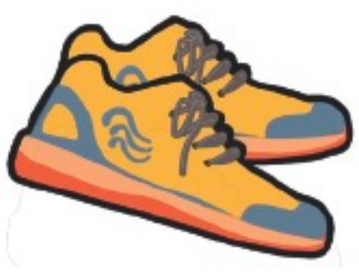

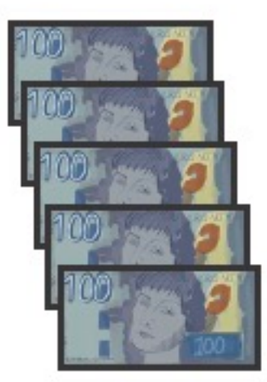

510 kr ≈ _____kr

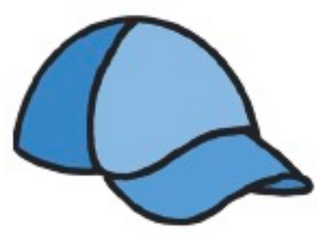

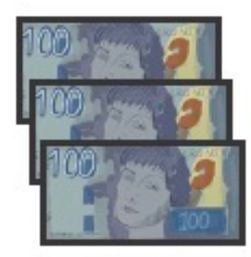

280 kr ≈ _____kr

510 kr + 280 kr ≈ _____kr + _____kr = _____kr

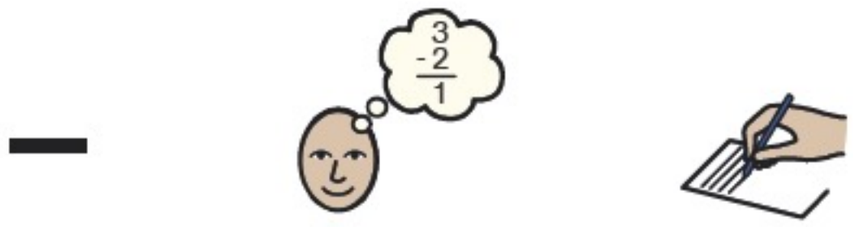

Ta bort. Räkna ut och skriv.

486 – 125

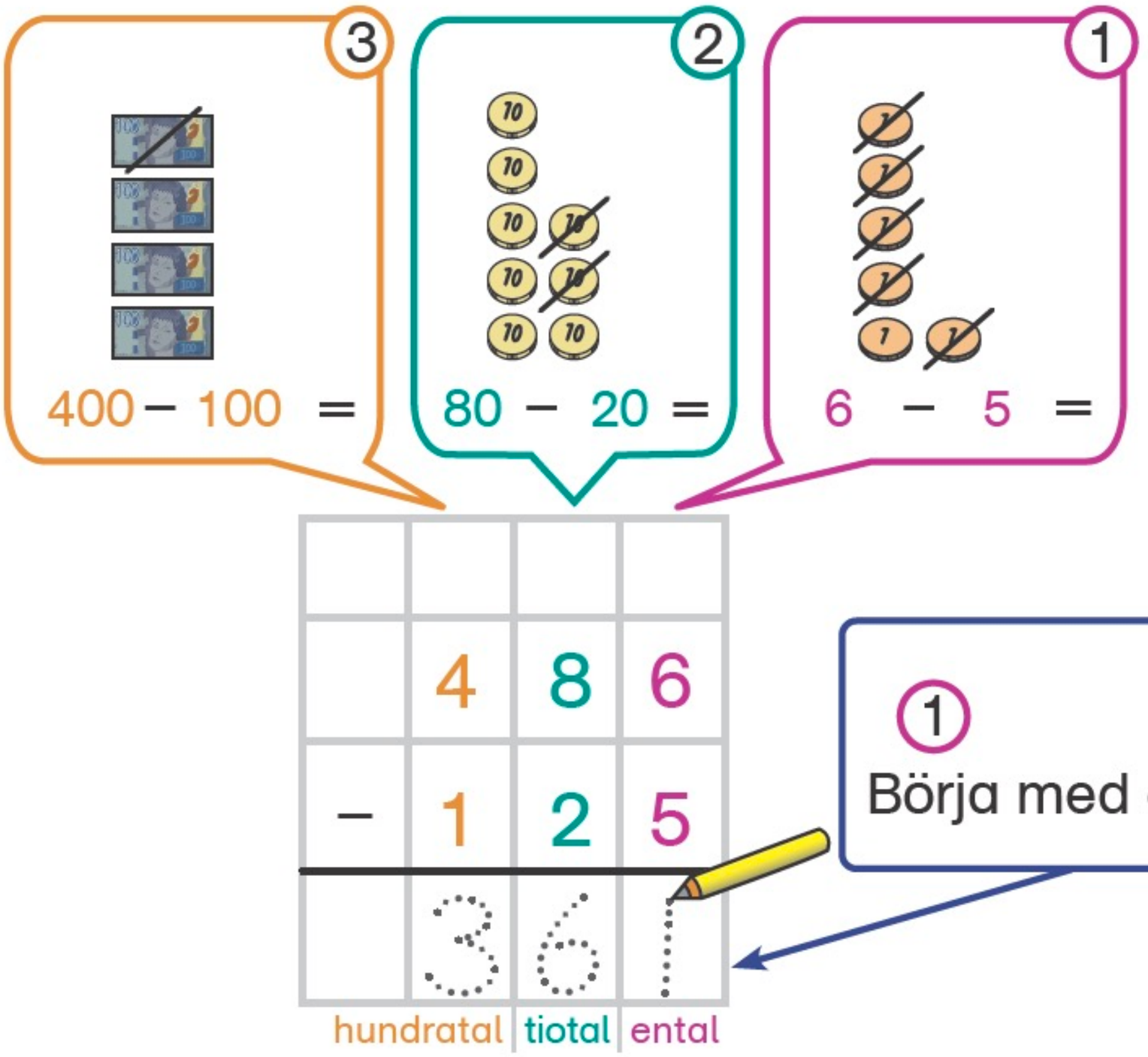

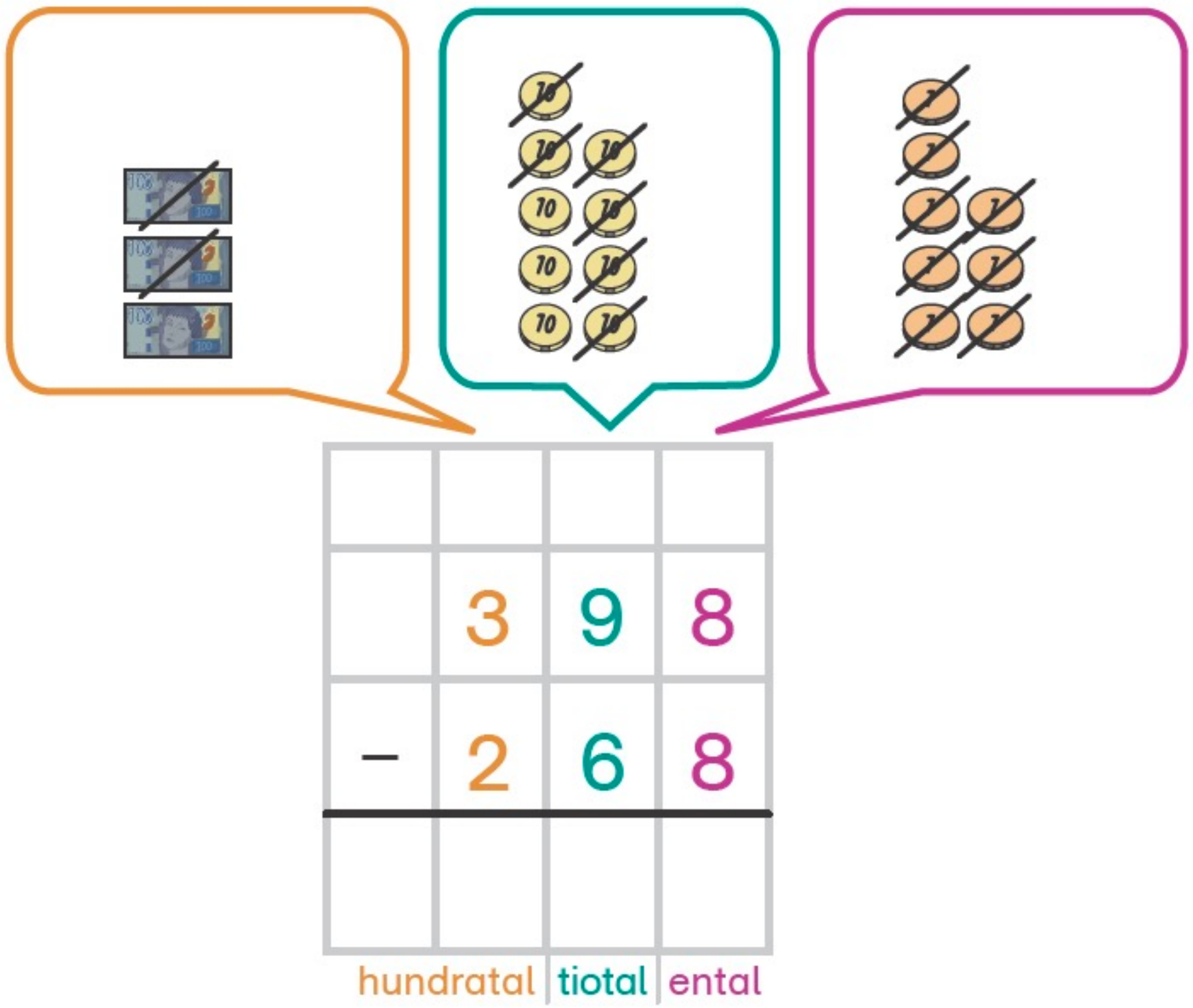

+

$$\begin{array}{r} 3 \\ +2 \\ \hline 5 \end{array}$$

Är svaret rätt? Kryssa ja eller nej.

	5	1	2
+	2	0	6
	7	1	8

ja nej

	3	6	3
+	1	3	4
	2	9	7

ja nej

	6	3	8
+		5	1
	6	8	9

ja nej

−

$$\begin{array}{r} 3 \\ -2 \\ \hline 1 \end{array}$$

Är svaret rätt? Kryssa ja eller nej.

	9	8	5
−		4	2
	9	4	3

ja nej

	4	9	7
−	3	9	3
	1	0	5

ja nej

	8	4	6
−	5	2	0
	3	6	6

ja nej