


Skriv hur många de är tillsammans.











$10 + 20 = 30$

$30 + 30 = \underline{\hspace{2cm}}$

$50 + 40 = \underline{\hspace{2cm}}$



Skriv hur mycket det kostar tillsammans.

 	 	 	 	 
---	---	--	---	---



40 kr




20 kr

40 kr

+

20 kr

=



kr



20 kr



30 kr

20 kr

+

30 kr

=

kr



10 kr



70 kr

10 kr

+

70 kr


=

kr




12


12



Skriv hur många tiotal och ental de är tillsammans.




60




tiotalental

= 60 + 4




50




tiotalental

= 50 + 6




70




tiotalental

= 70 + 9




80




tiotalental

= 80 + 3




60




tiotalental

= 60 + 7



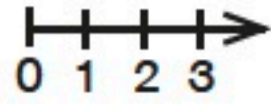
90



tiotalental

= 90 + 2

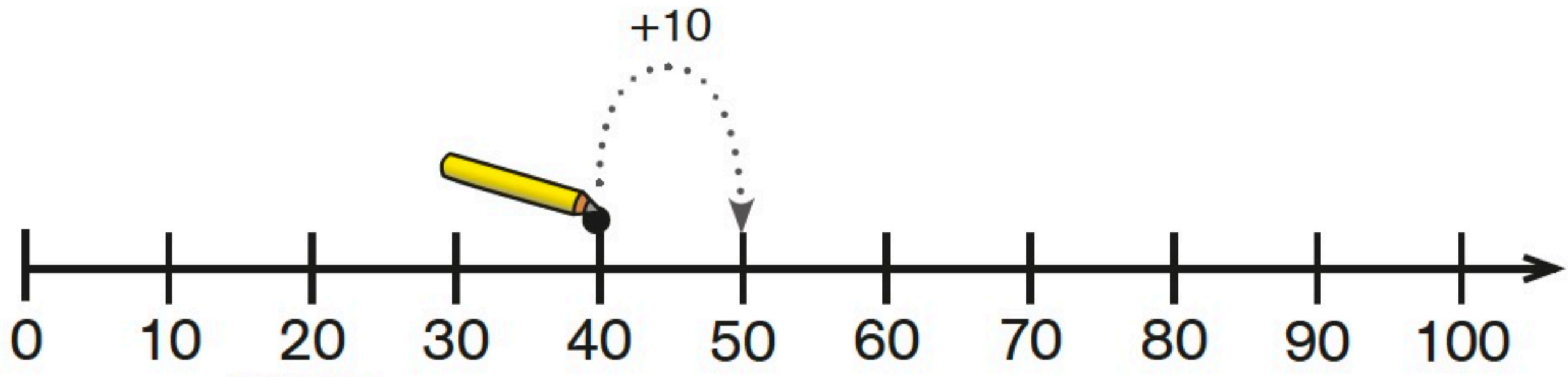
+



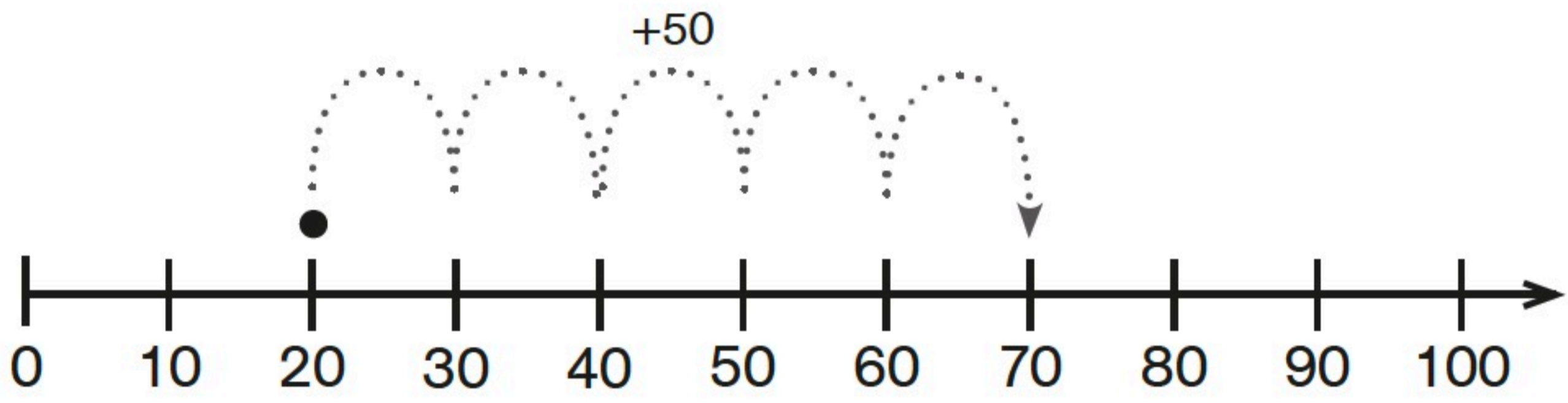
123



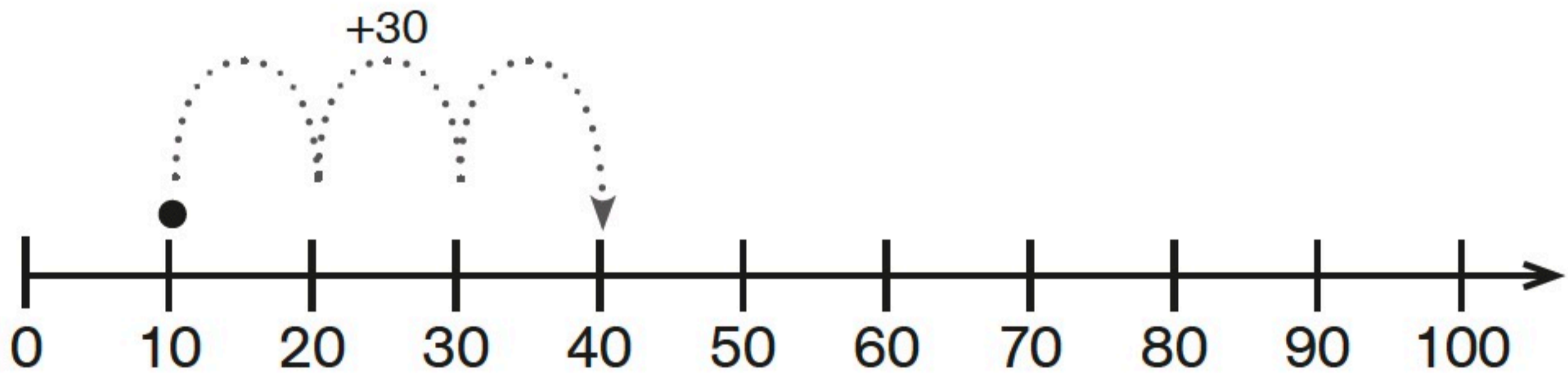
Lägg till på tallinjen. Skriv talet du hamnar på.



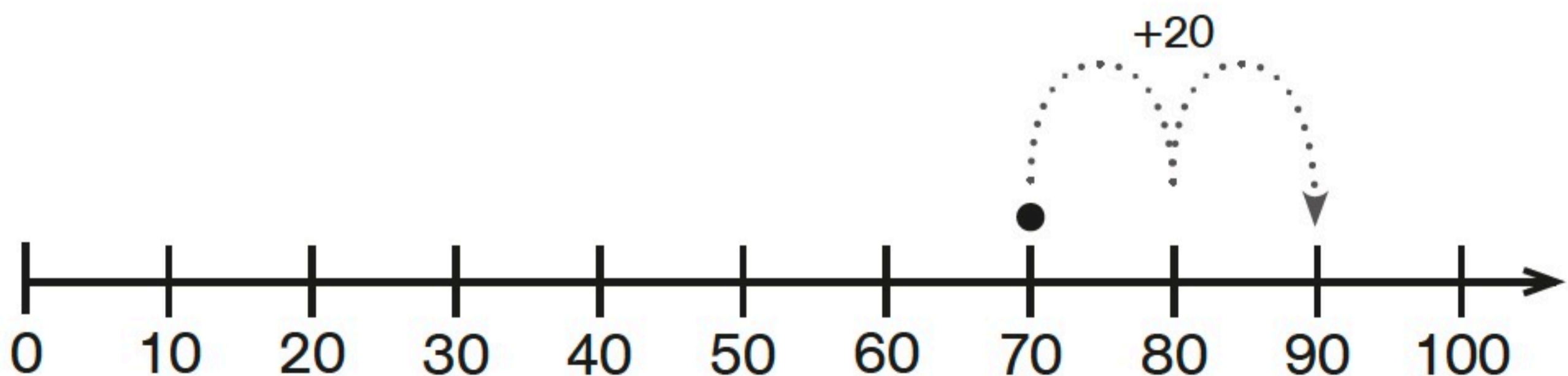
40 + 10 = 50



20 + 50 = _____



10 + 30 = _____



70 + 20 = _____