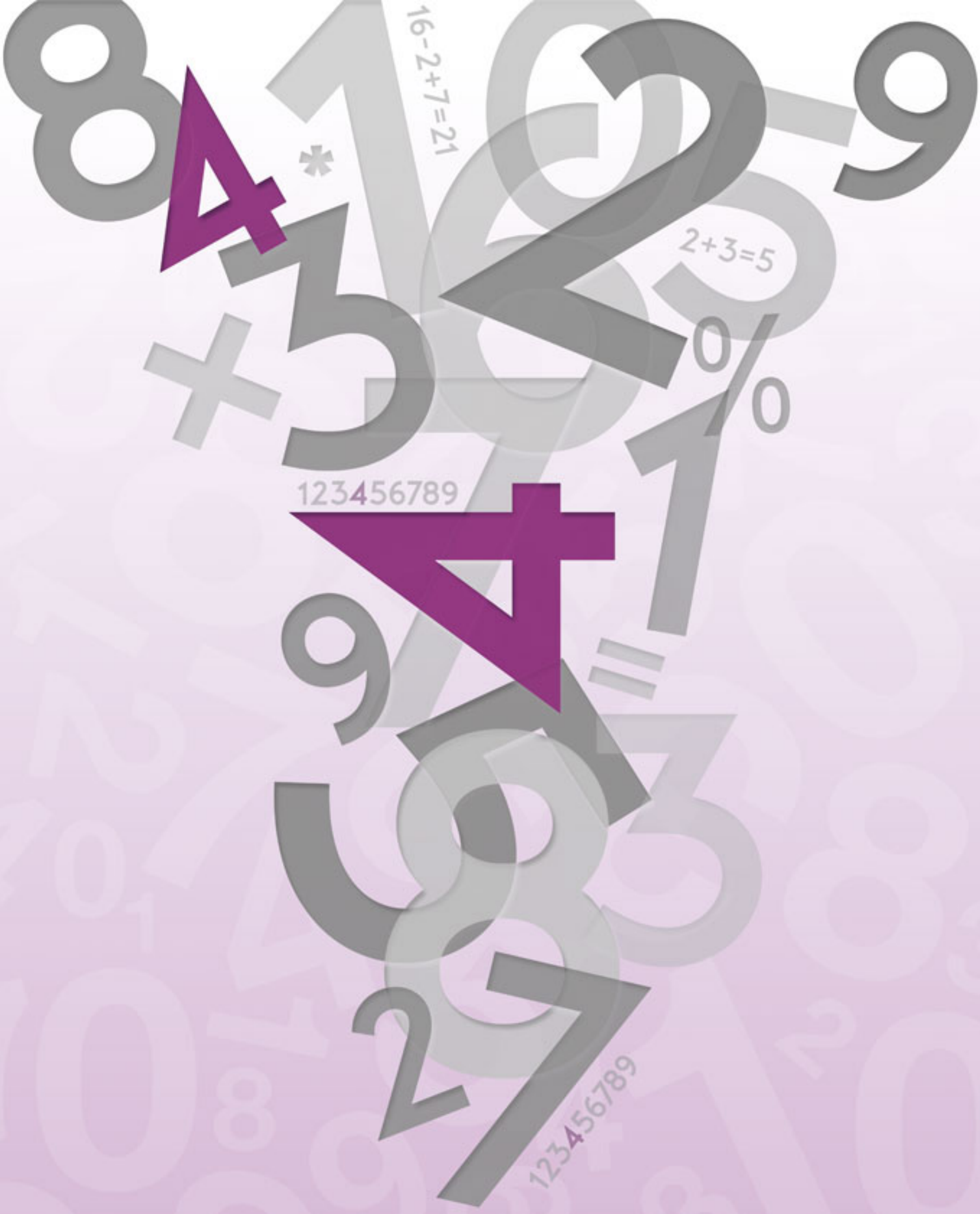

ROLIG RÄKNING 4

LENA HEDLUND

Skriv hur många tior och enkronor som finns på varje rad.

	Tior	En-kronor
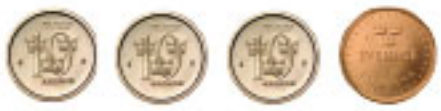		
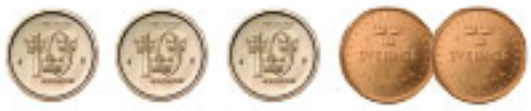		
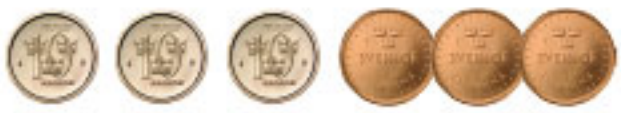		
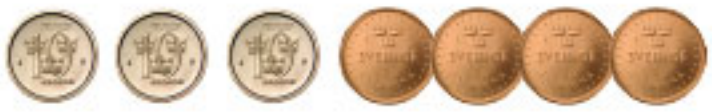		
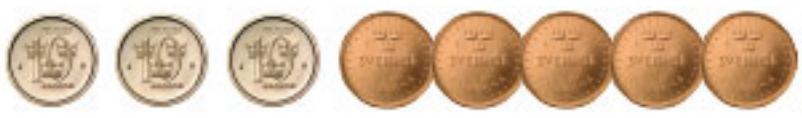		
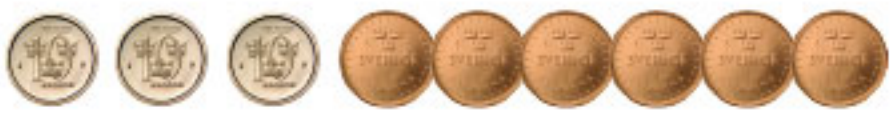		
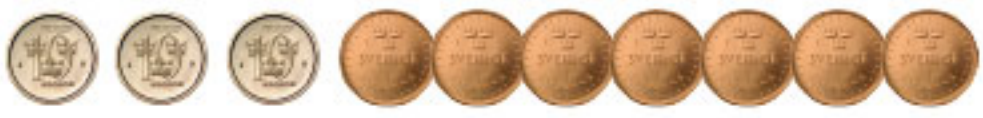		
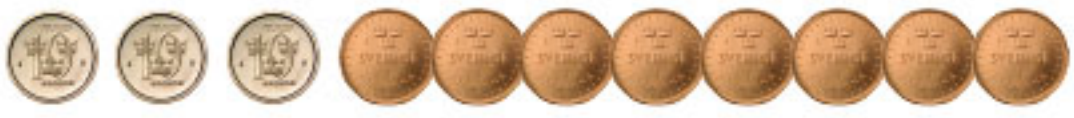		
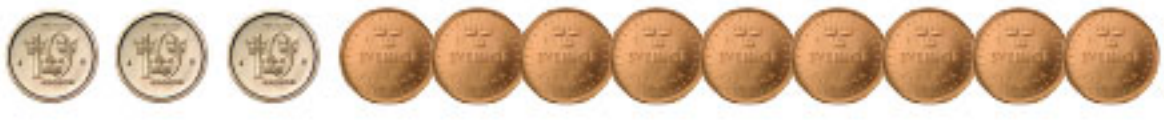		
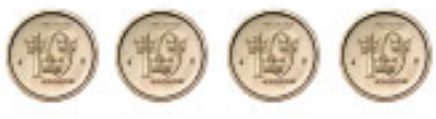		

Skriv talen från 1–40.

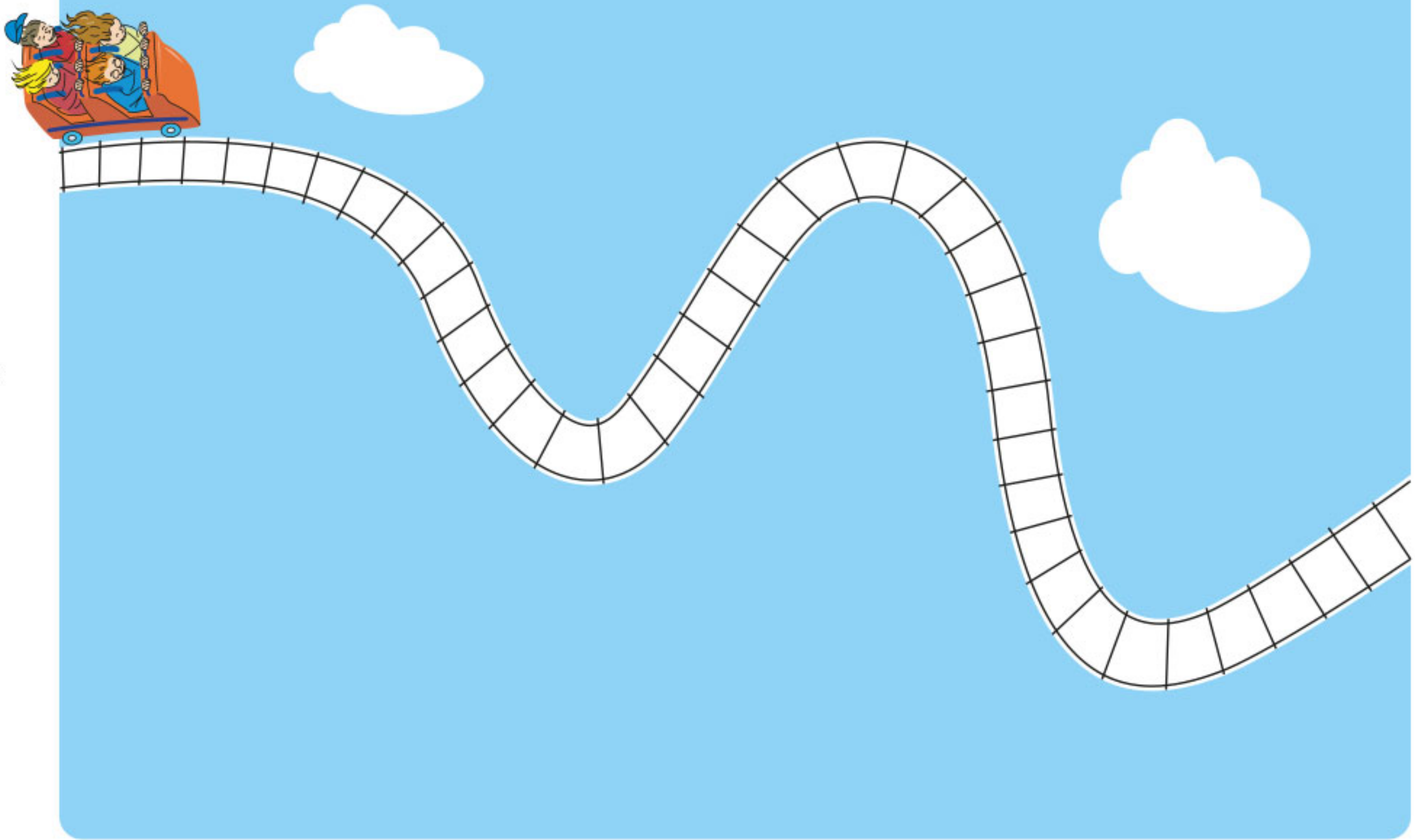

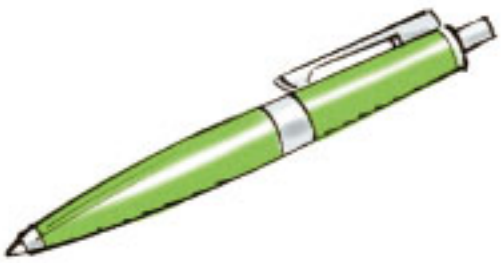

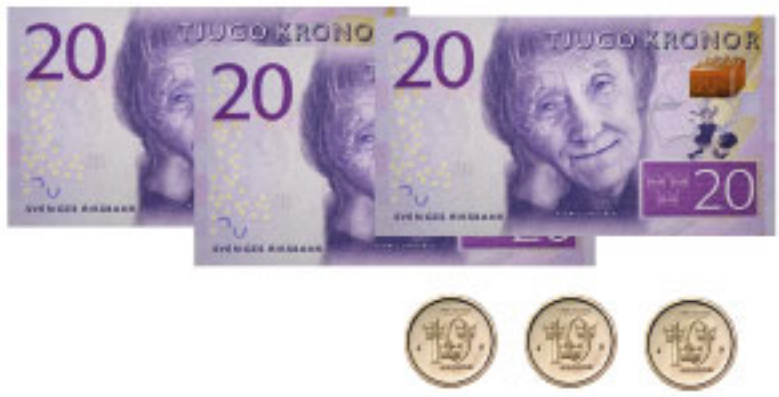

_____ kronor

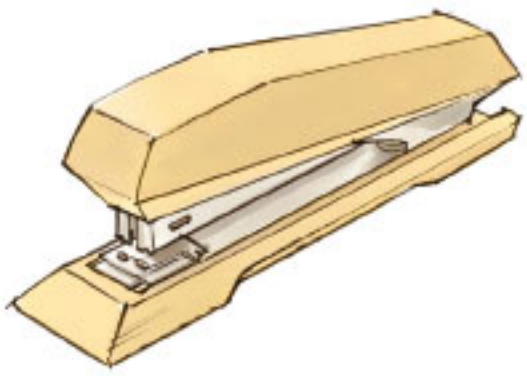

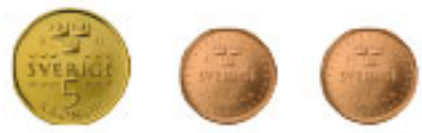

_____ kronor

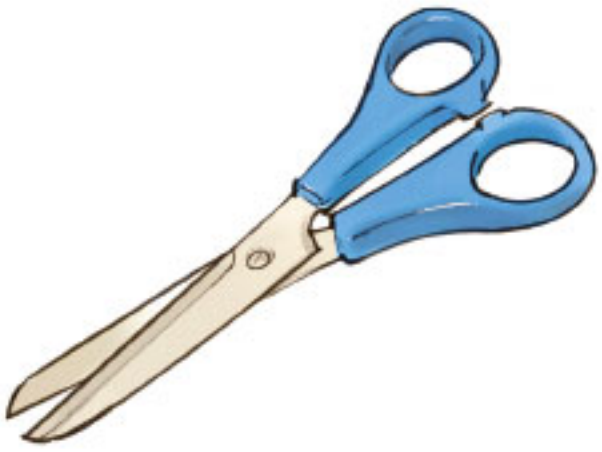

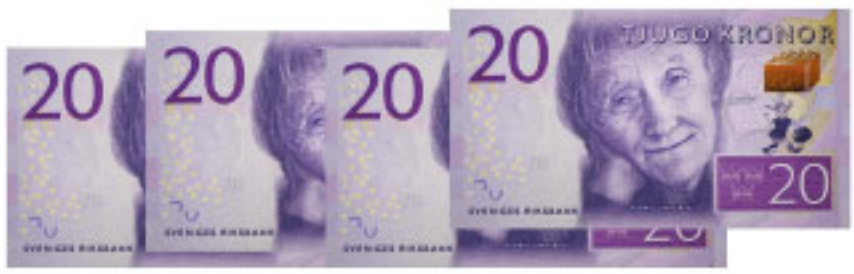

_____ kronor

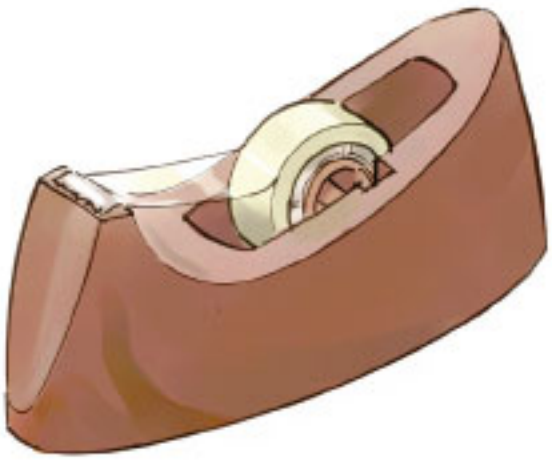

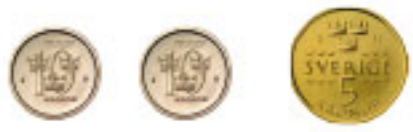

_____ kronor

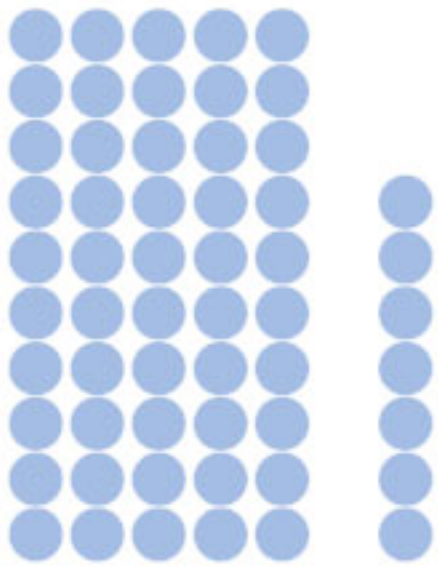

_____ + ____ = _____

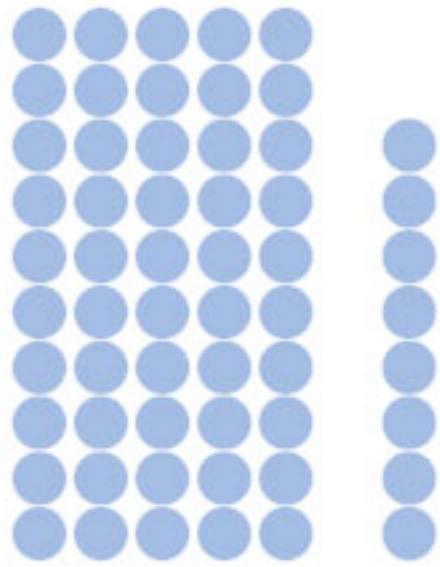

_____ + ____ = _____

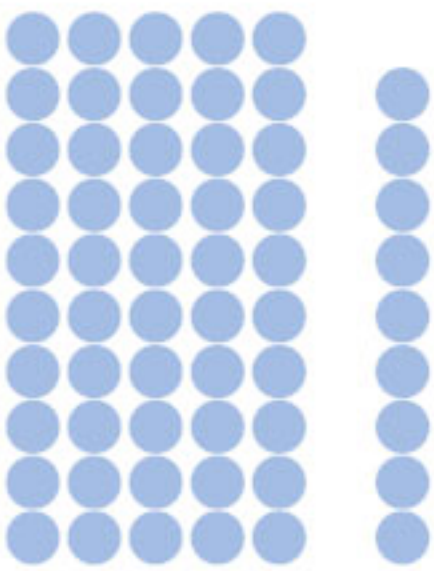

_____ + ____ = _____

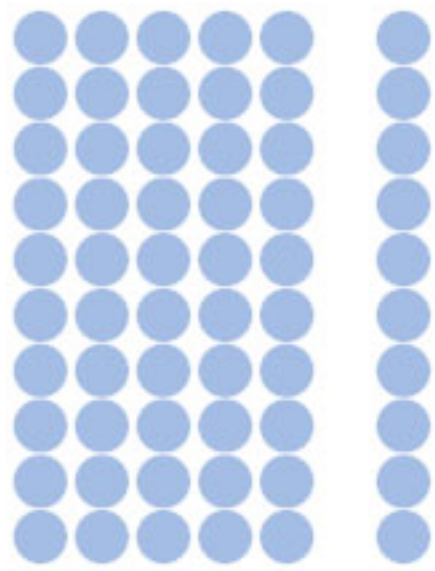

_____ + ____ = _____

50 + 1 = _____

50 + 3 = _____

50 + 5 = _____

50 + 7 = _____

50 + 9 = _____

50 + 10 = _____

50 + 2 = _____

50 + 4 = _____

50 + 6 = _____

50 + 8 = _____

Hur mycket är klockan?

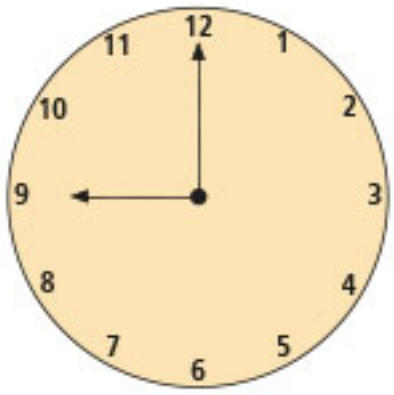

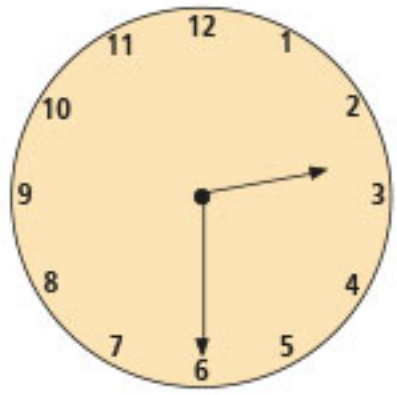

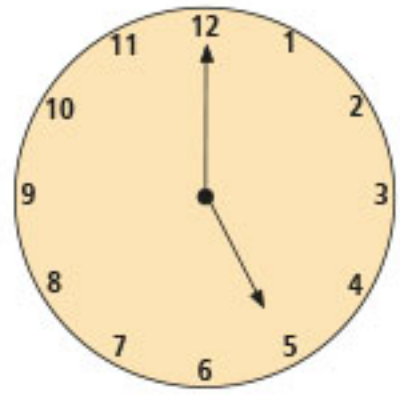

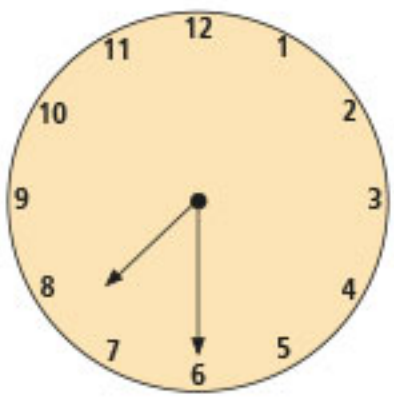

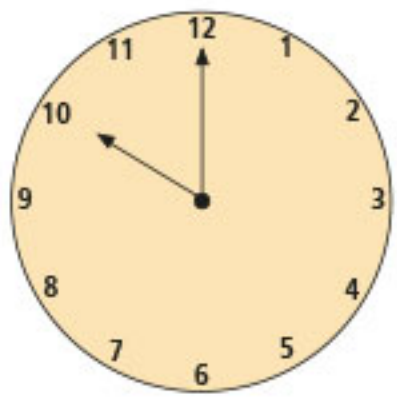

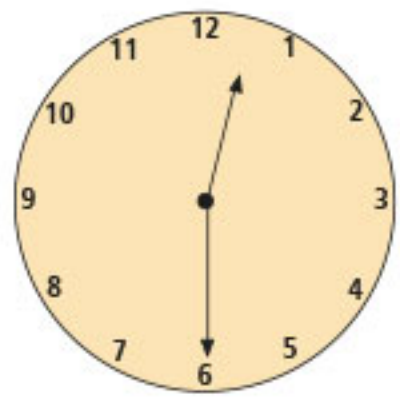

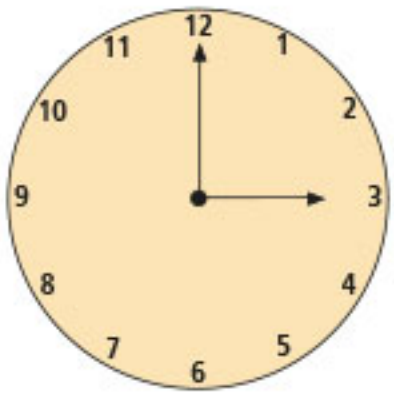

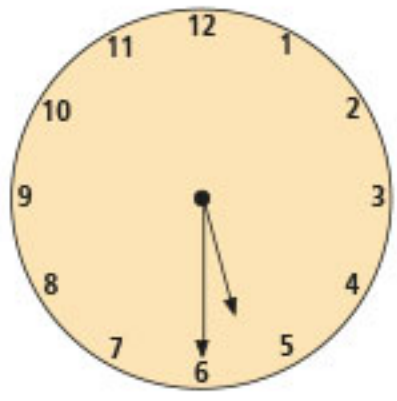

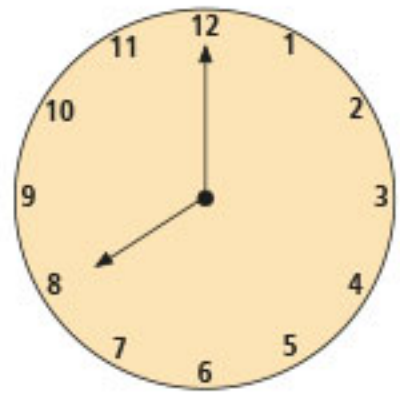

9.00

21.00

nio